MARIANOPOLIS COLLEGE

Ear Training Practice Test

Instructions: The written part is to be used in conjunction with the .mp3 file: Ear Training Practice Test Audio. If you need to use the pause function between some examples, that's fine. The actual test will contain more examples than this, but this is the basic requirement you need to pass. The timings beside each section of the written test refer to their approximate placements in the audio file.

Part A Scales (14 sec.)
For the following, identify the quality of each scale you hear: either major, natural minor, harmonic minor, or melodic minor.

1._____

2._____

3. _____

4._____

Part B Melodic Fragments (2 min. 36 secs.)
For each of the following, you will hear a D major chord followed by 4 notes. Indicate the *scale degrees* of the notes you hear. The first example is shown for you.

ex. 5 6 7 8

1. _____

2._____

3_____

4._____

5._____

Part C Intervals (6 min. 15 sec.)
For each of the following, the first note of the interval is given. Write the second note of the interval on the staff and indicate the size and quality of the interval below the staff.

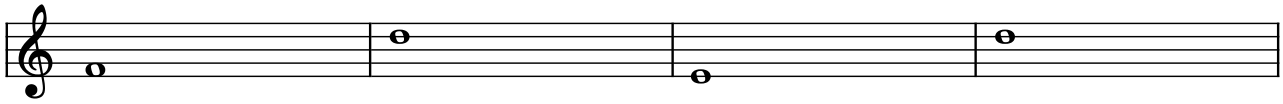

_____ _____ _____ _____

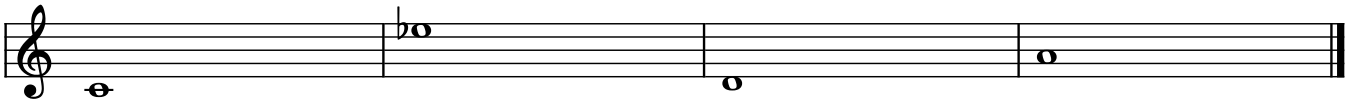

_____ _____ _____ _____

Part D Melodies (9 min. 15 sec.)

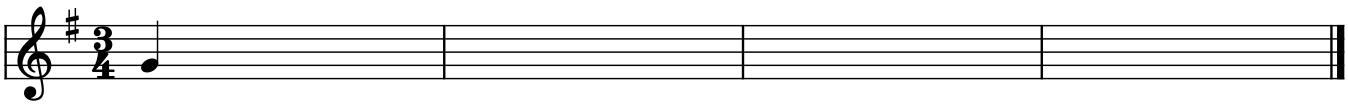

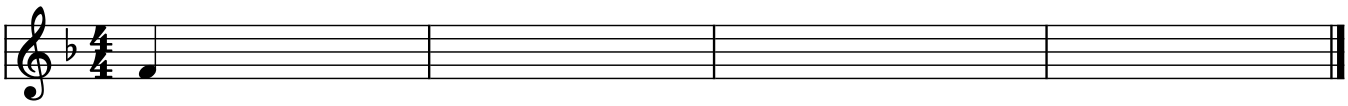

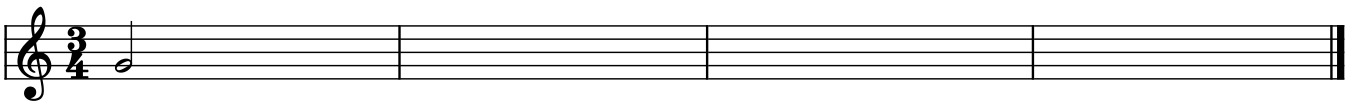

For the following, you will hear a chord in the key followed by a measure of quarter notes, followed by a short melody. The first note is given. Notate the rest of the melody you hear.

Part E Triads (14 min. 56 sec.)
For the following, indicate whether the triad you hear is major or minor, and its inversion (Root, 1st inv., 2nd inv.).

1._____ 5._____

2._____ 6._____

3._____ 7._____

4._____ 8._____

Part F Bass Lines (19 min. 39 sec.)
For the following harmonic progressions, notate the *scale degrees* of the bass notes you hear. (e.g. in C major, C is 1, D is 2, E is 3, etc.)

1. _____ _____ _____ _____

2._____ _____ _____ _____

Practice Ear Training Test Answers

Part A - Scales

1. Harmonic Minor
2. Major
3. Melodic Minor
4. Natural Minor

Part B Scale Degrees

Ex. 5 6 7 8
1. 3 2 1 3
2. 1 5 6 5
3 2 1 3 5
4. 5 6 5 3
5. 8 7 6 5

Part C Intervals

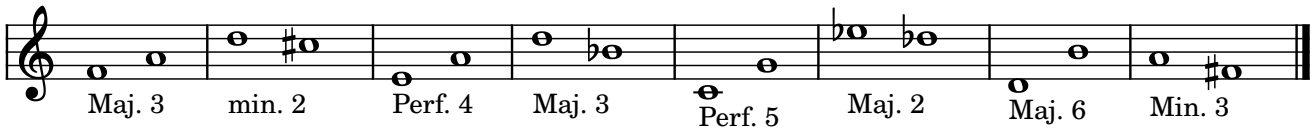

Part D Melodies

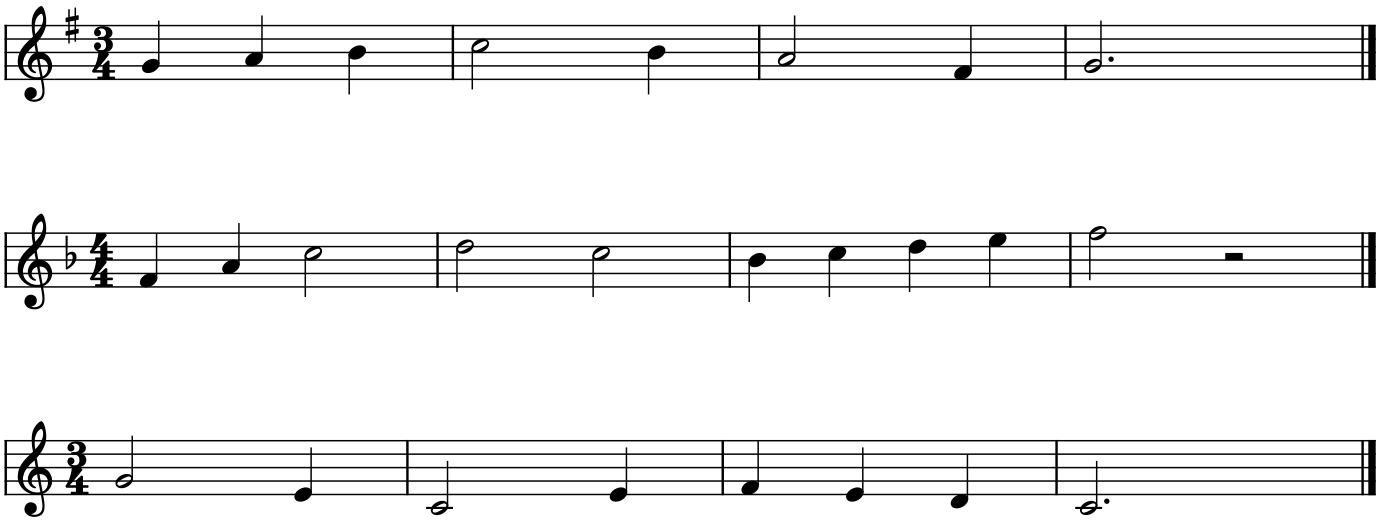

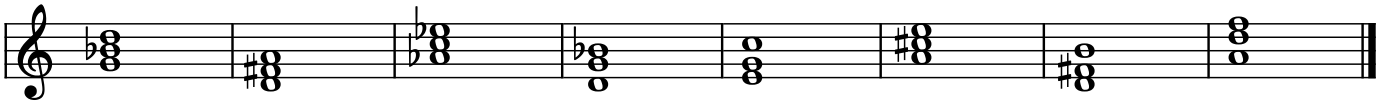

Part E Triads

You do not need to notate the chords, they are just here for your information.

1. Minor Root
2. Major Root
3. Major Root
4 Minor Second Inversion
5. Major First Inversion
6. Major Root
7. Minor First Inversion
8. Minor Second Inversion

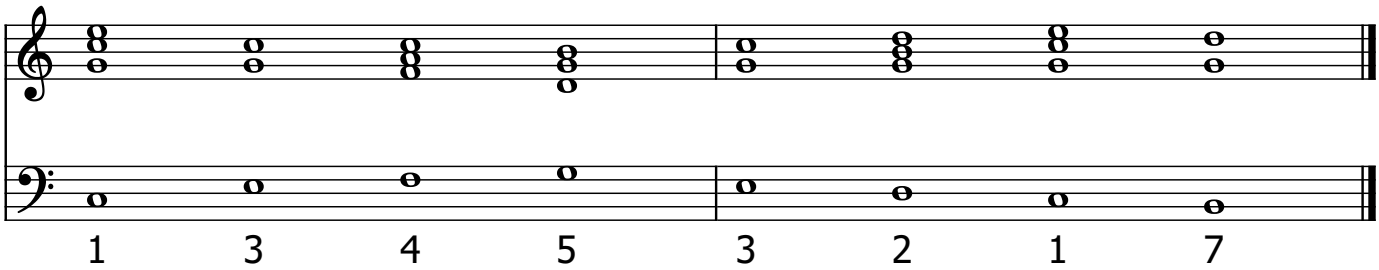

Part F Bass Line Scale Degrees

You do not need to indicate anything except the bass note scale degrees.